Triangle Trigonometry – Area of a Triangle (Using Three Formulas)

Area of a Triangle Formula # 1	Area of a Triangle Formula # 2	Area of a Triangle Formula # 3
Area = _____ where given Δ has a _____	Area = _____ where given Δ is _____	Area = _____ where _____ and given Δ is _____

<u>Examples</u>: Using the appropriate formula, find the area of each triangle. Round to tenth place.

1.)

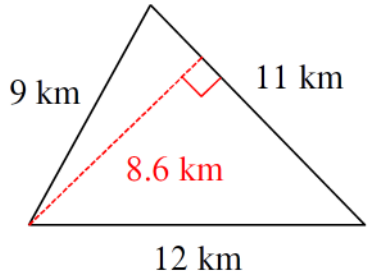

2.)

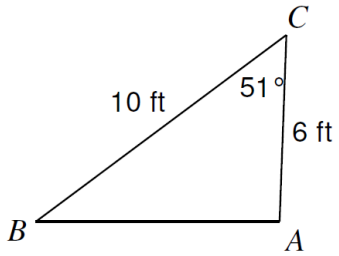

3.)

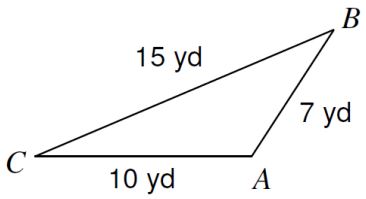

4.)

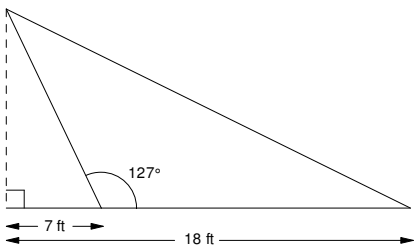

5.)

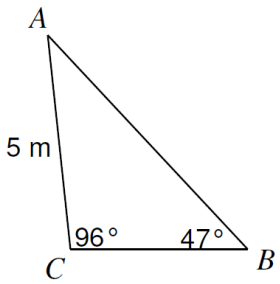

6.)

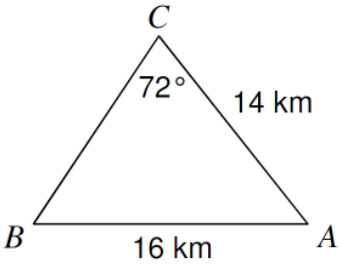