Advanced Functions – Area of Triangles WS Name: _____

I. Find the area of each given triangle. Round to tenth place. Make sure include units in answer. Must show work to receive FULL credit!!

1.)

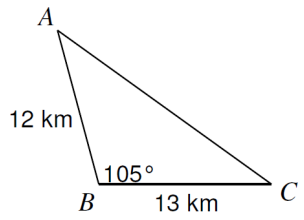

2.)

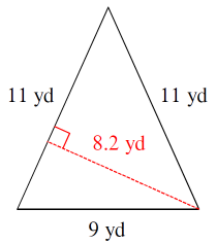

3.)

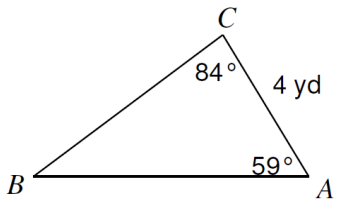

4.)

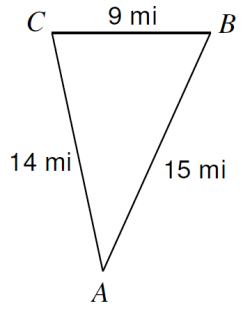

5.)

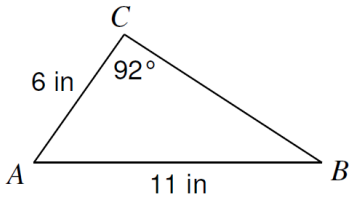

6.)

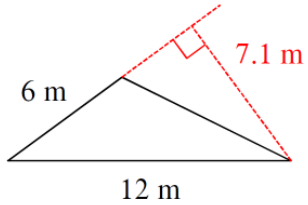

7.)

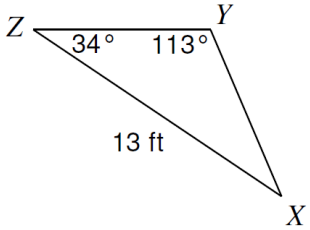

8.)

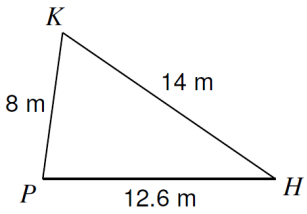

9.)

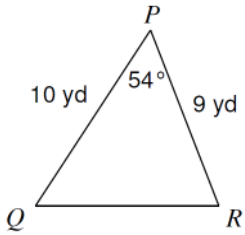

10.)

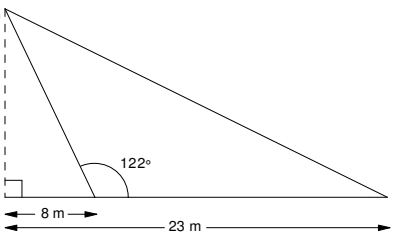

11.)

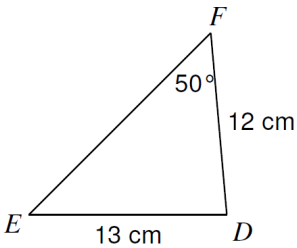

12.)

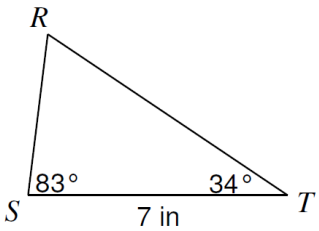