7.3 – Area of a Triangle: Using Two Different Formulas

Area of a Triangle Formula # 1	Area of a Triangle Formula # 2
Area = _____ or _____ where given Δ has a _____ 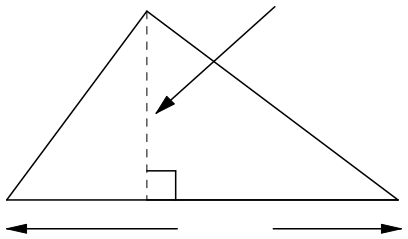	Area = _____ or _____ where given Δ is _____ 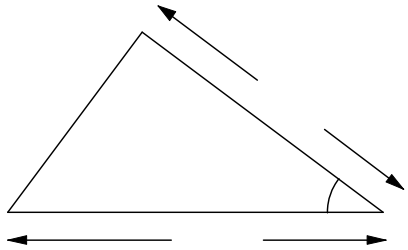

Example 1 – Simple (One to Two Steps): Find the area of the triangle. Round to tenth place.

a.)

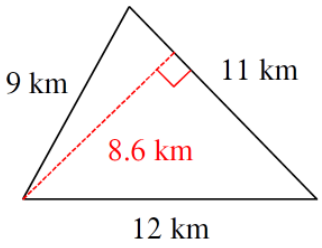

b.)

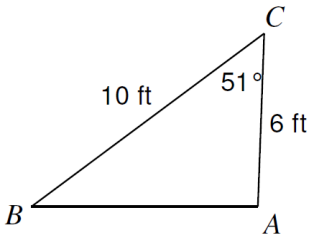

c.)

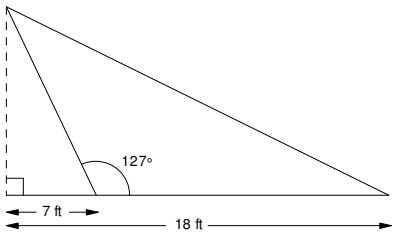

Example 2 – Complex (More than Two Steps): Find the area of the triangle. Round to tenth place.

a.)

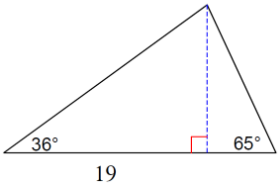

b.)

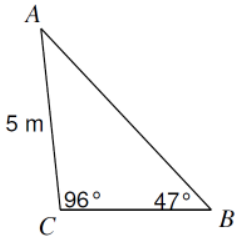

c.)

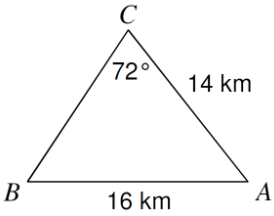

d.)

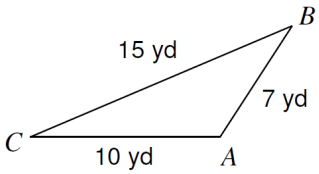